https://xtremepape.rs/

Section A
Answer **all** questions in this section.

A1 The drawings below show two designs for boxes made from card. In the spaces provided complete:

(a) the isometric drawing of design **A**; [6]

(b) the orthographic views of design **B**. [4]

	orthographic views	isometric
A	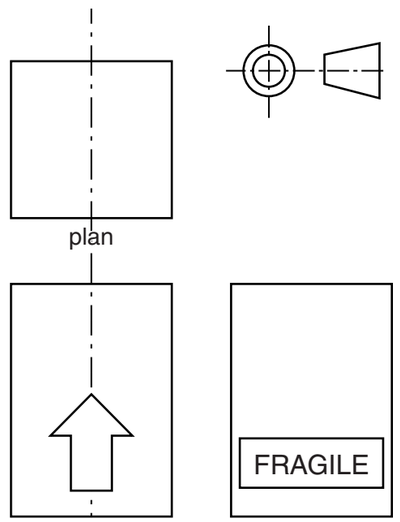	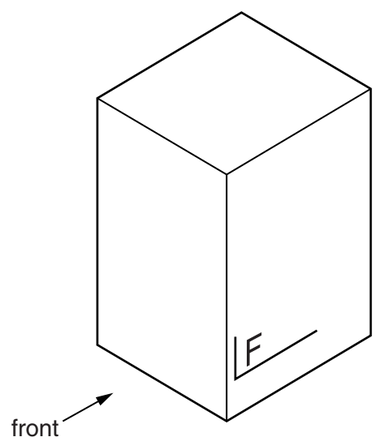
B	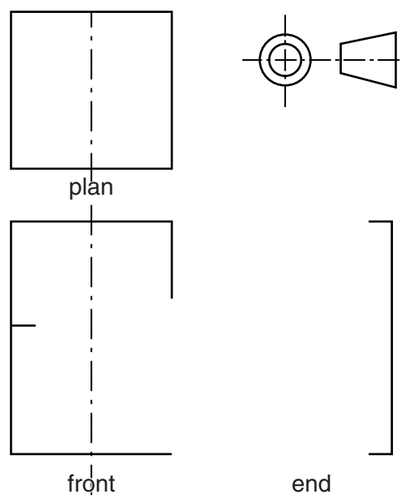	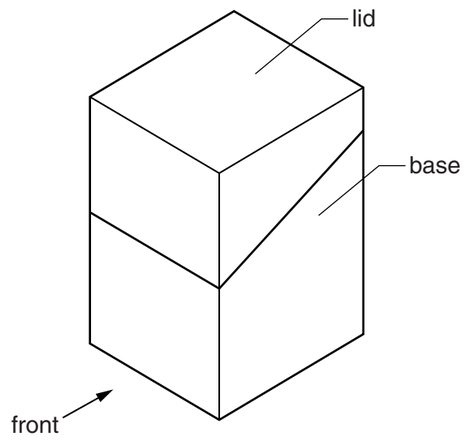

A2 **(a)** The word FRAGILE is printed on a self-adhesive vinyl label and attached to design **A**. State **two** reasons why self-adhesive vinyl is suitable for this application.

1. .....

..... [1]

2. .....

..... [1]

(b) The lid for design **B** lifts off the base. Use a sketch and notes to show a design that allows the lid to lift off the base. [2]

For Examiner's use

https://xtremepape.rs/

A3 The box in design **A** is divided into four equal parts by slotting together two pieces of corrugated card.

(a)

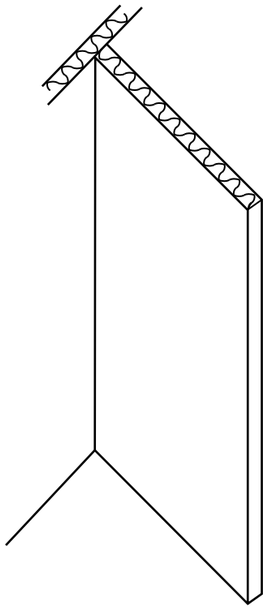

(i) Complete the planometric drawing below of the two pieces of corrugated card slotted together at right angles. [4]

(ii)

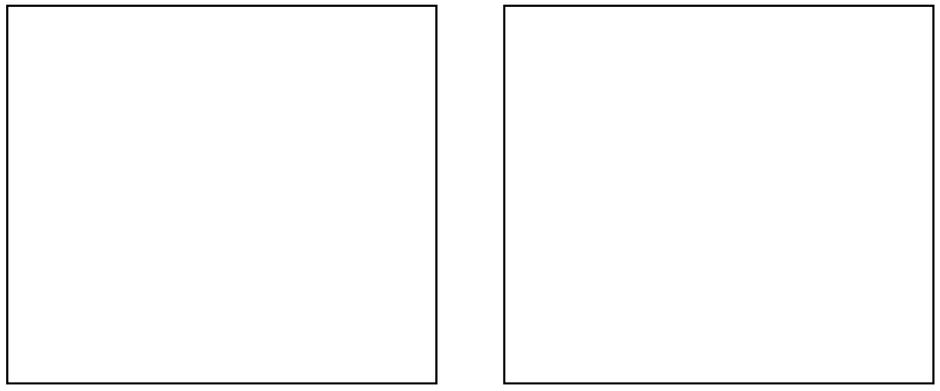

The two pieces of corrugated card which make the divider are shown below.

Draw the slots required to join the card at right angles. [3]

(b) The box in design **B** is available in three sizes. The 2015 sales of each size is shown below.

	large	medium	small
sales	1200	600	900

Draw a bar chart to show the sales of the different size boxes. Use labels to enhance the appearance of the drawing. [4]

© UCLES 2016

https://xtremepape.rs/

Section B
Answer **either** question **B4** or **B5**.

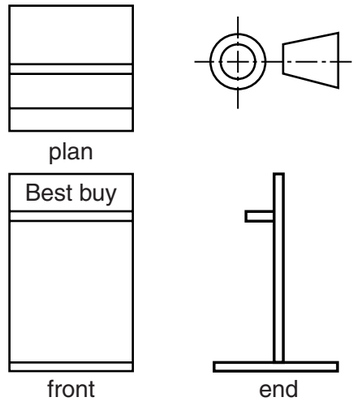

B4 Orthographic views of a point of sale display stand are shown on the right.

(a)

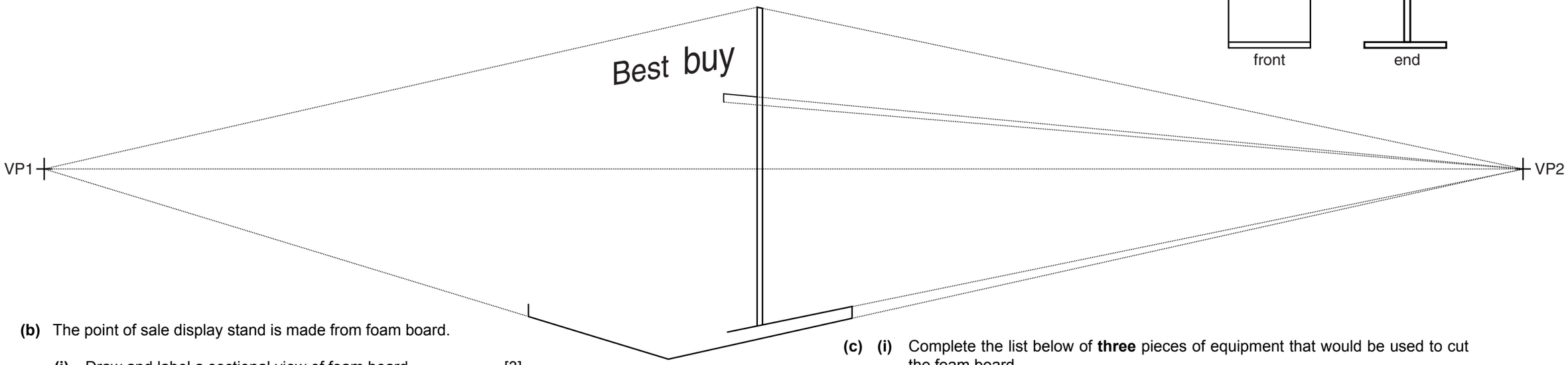

Complete the estimated two-point perspective drawing below of the point of sale display stand. [15]

(b) The point of sale display stand is made from foam board.

(i) Draw and label a sectional view of foam board. [3]

(ii) State **two** properties of foam board that make it suitable for the point of sale display stand.

1. ..... [1]

2. ..... [1]

(c) **(i)** Complete the list below of **three** pieces of equipment that would be used to cut the foam board.

1. Cutting mat

2. ..... [1]

3. ..... [1]

(ii) Use a sketch and notes to explain how to use a stencil to apply lettering to the point of sale display stand. [3]

For Examiner's use

0445/23 Oct/Nov 2016 **1 hour**

Centre Number ..... Candidate Number ..... Candidate Surname ..... Other Names ..... **[Turn over**

https://xtremepape.rs/

B5 A sketch of a blister package for batteries is shown on the right.

(a)

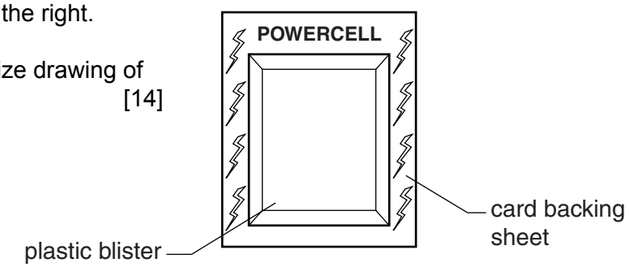

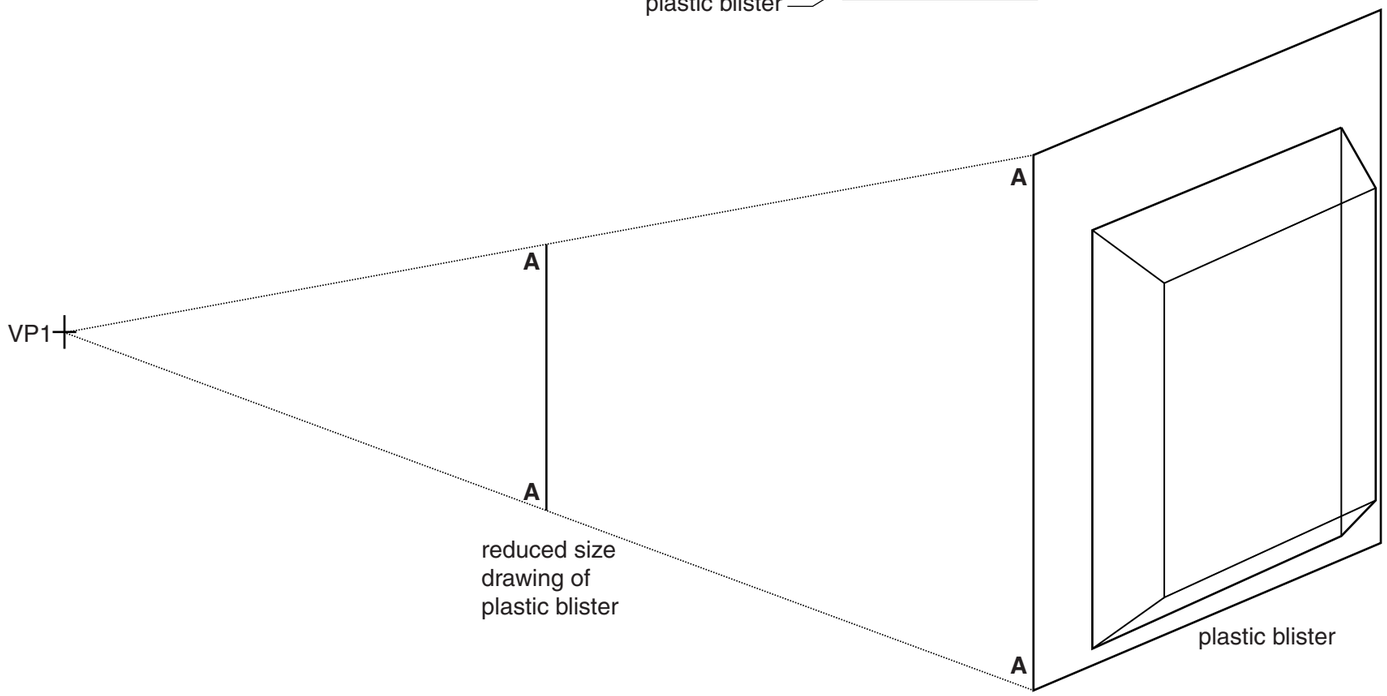

Complete the drawing below to show a reduced size drawing of the plastic blister. [14]

(b) The design on the card backing sheet is printed by lithography. Use sketches and notes to describe the process of lithography. [7]

(c)

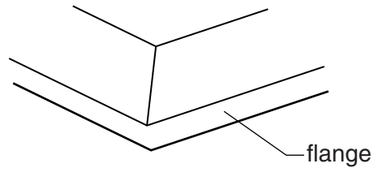

Explain why the flange is needed on the plastic blister.

.....

.....

.....

..... [2]

(d) Use a sketch and notes to show a modification to the card backing sheet that will allow the blister package to hang on a rack. [2]

© UCLES 2016